Leçon 13 : les solides

⇨ Je sais reconnaitre les principaux solides

Ceux qui ne roulent pas	***Ceux qui roulent***
le cube 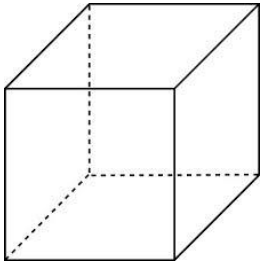	la boule 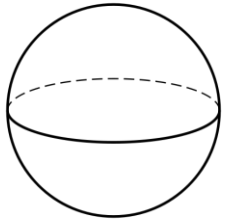
le pavé 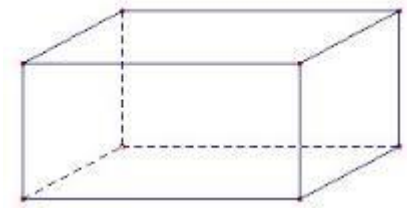	le cylindre 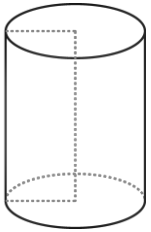
la pyramide 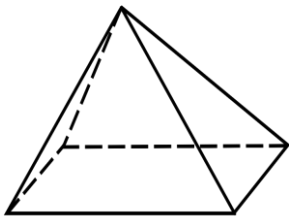	

⇨ Je connais le vocabulaire

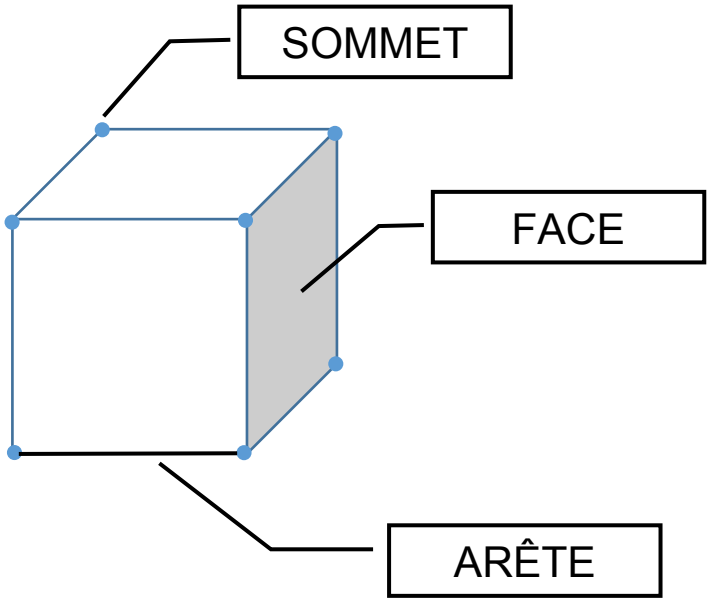

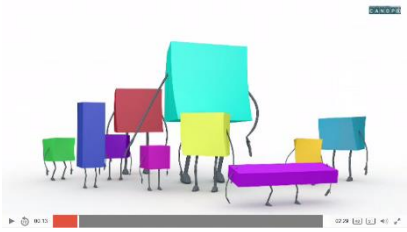

https://lc.cx/38hQ

Prénom : _____ Fiche 88 CE1

Les solides

1

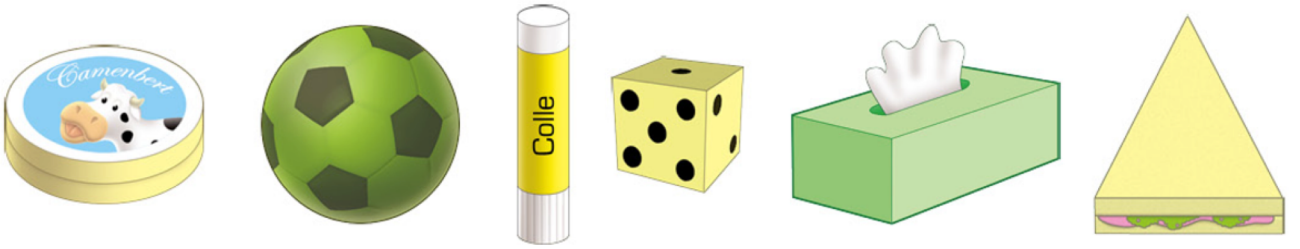

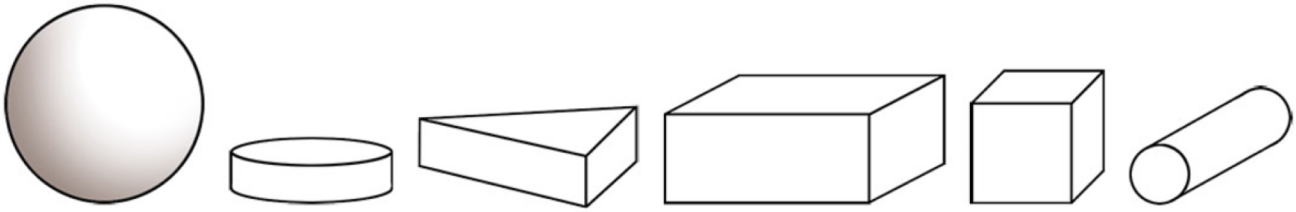

Relie ce qui a la même forme.

a b c d e f

Classe les solides comme dans l'exemple.

ceux qui roulent	ceux qui glissent	ceux qui glissent et roulent
a	.....	.....

2

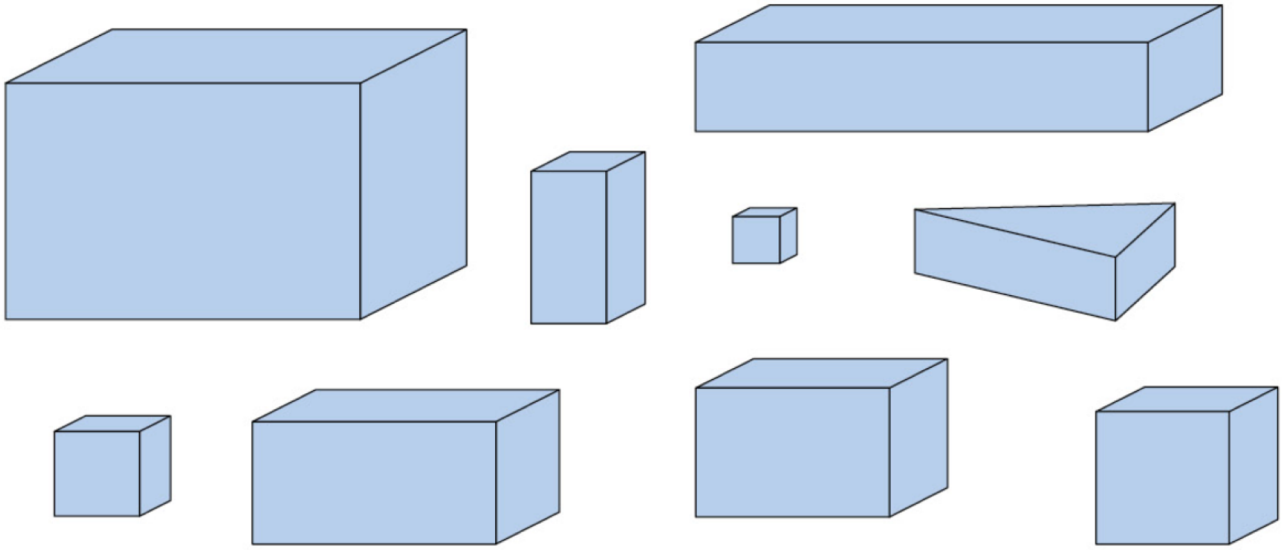

Barre l'intrus. Qu'est-ce qui est pareil dans tous les autres solides ?
Ces solides s'appellent des pavés.

Entoure les pavés qui semblent réguliers (leurs arêtes ont la même longueur).

Comment appelle-t-on un pavé régulier ? .....

Reconnaître les solides

3.

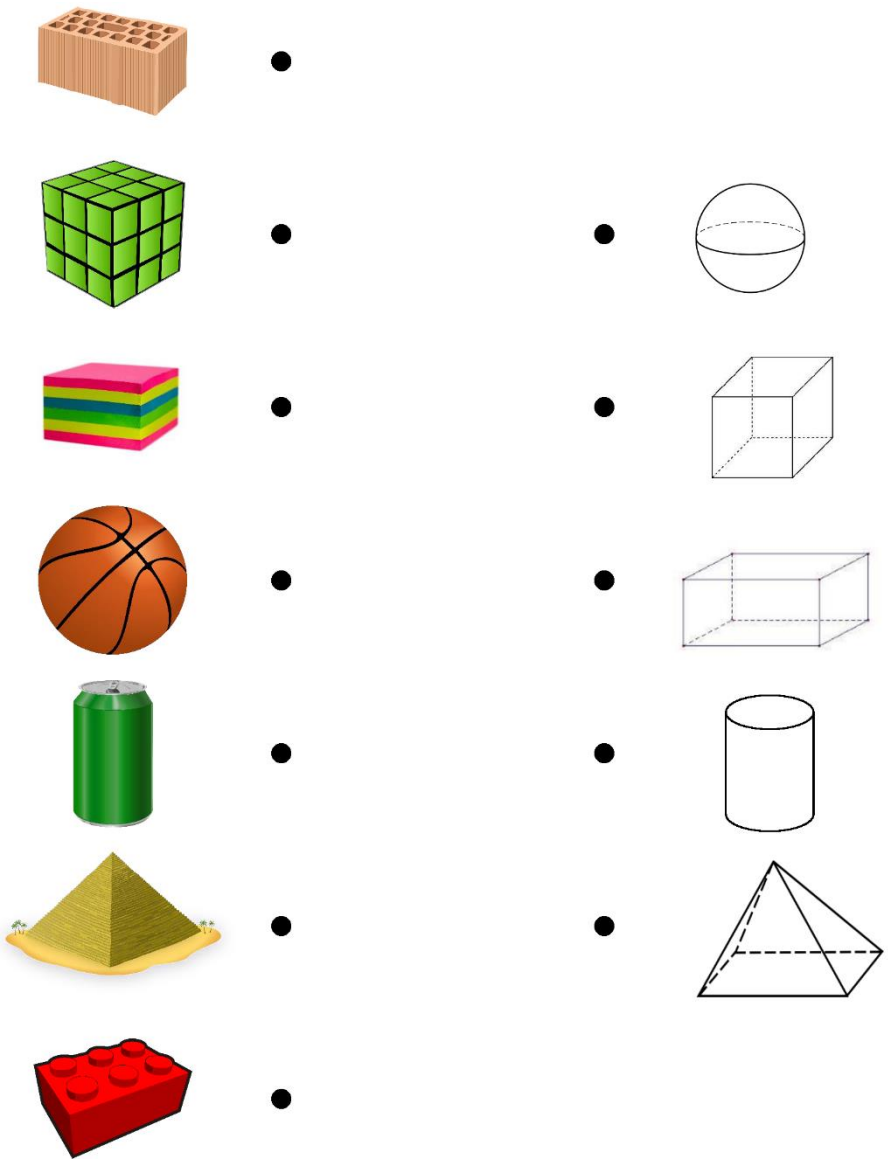

Relie les objets au solide qui leur ressemble :

4.

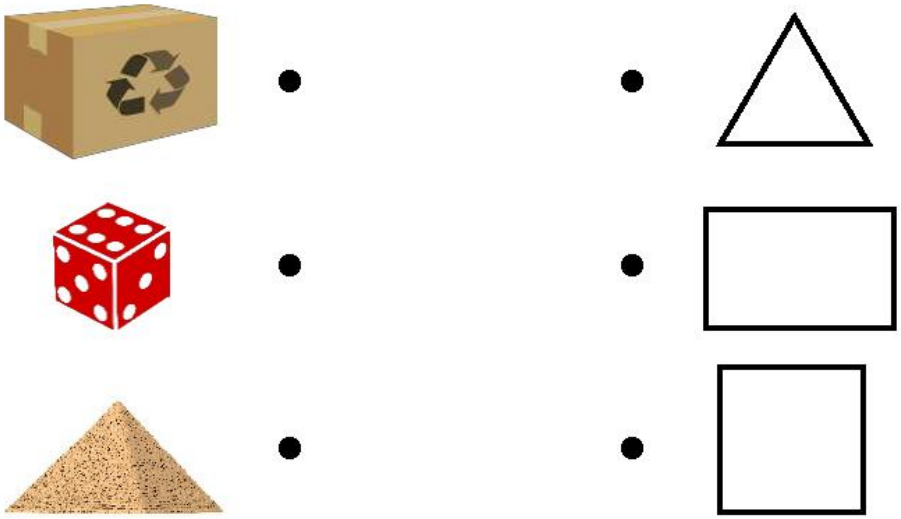

/ Relie les objets à une de leurs empreintes

5.

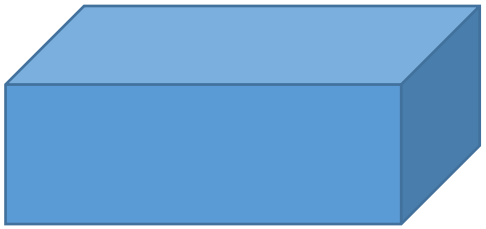

Complète :

Nombres de faces : _____

Nombre de sommets :_____

Nombre d'arêtes:_____